**1)**

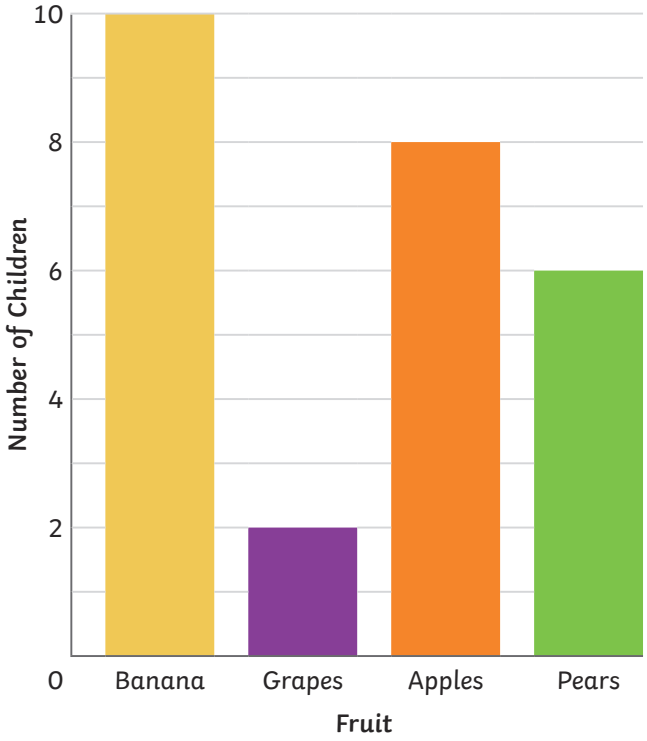

The children in Class A carried out a survey to find their favourite fruits. They presented the data in a bar chart.

**a)** Which fruit is the most popular?

**b)** How many children chose pears as their favourite?

**c)** What is the least popular fruit?

**d)** How many more children chose bananas than apples?

**e)** How many children chose apples and pears altogether?

**f)** Write a title for the bar chart.

**2)** The table shows how many children in Class A attend each after-school club.

| Club | Art | Football | Drama | Music |
|---|---|---|---|---|
| Total | 11 | 12 | 8 | 9 |

Draw a bar chart to represent the information in this table.

Think carefully about the scale you will choose.

**1)** Emily and Ben have both drawn bar charts to show how many children go to after-school club each day.

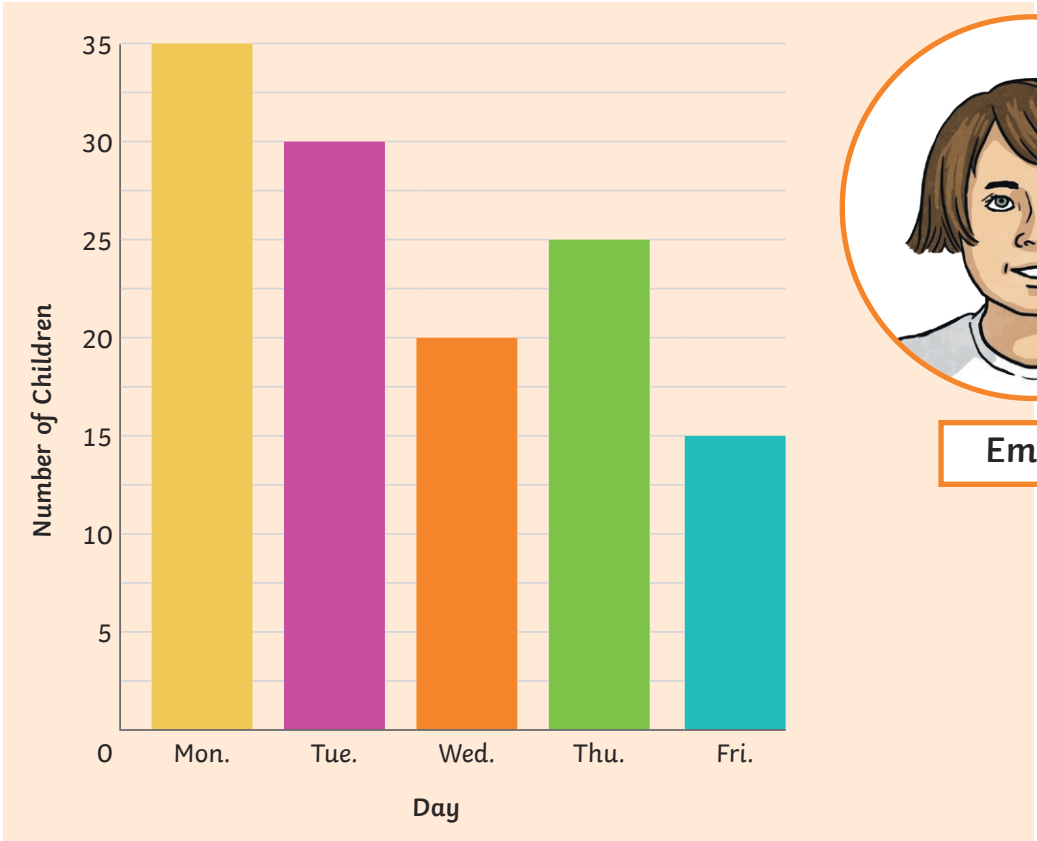


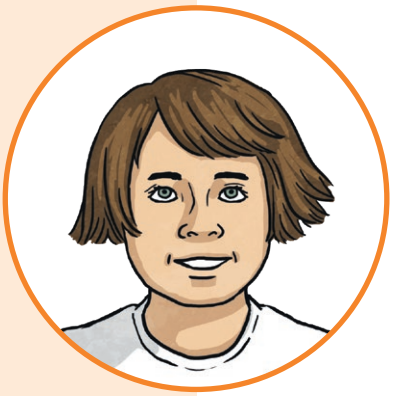

Emily

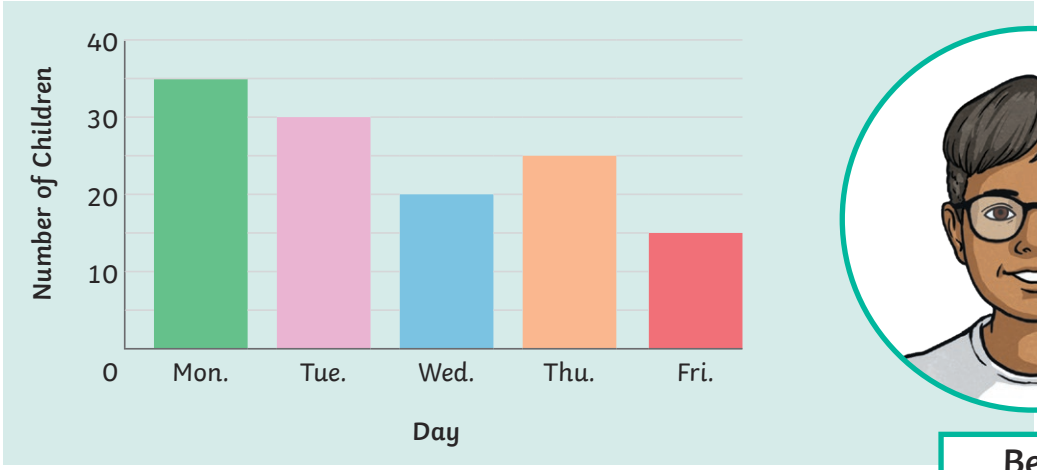


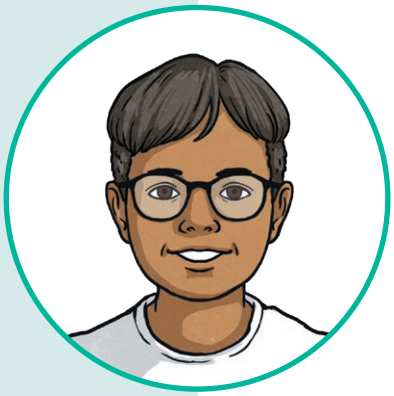

Ben

**a)** What is the same?

**b)** What is different?

**c)** Which bar chart do you think represents the data best? Why?

**1)**

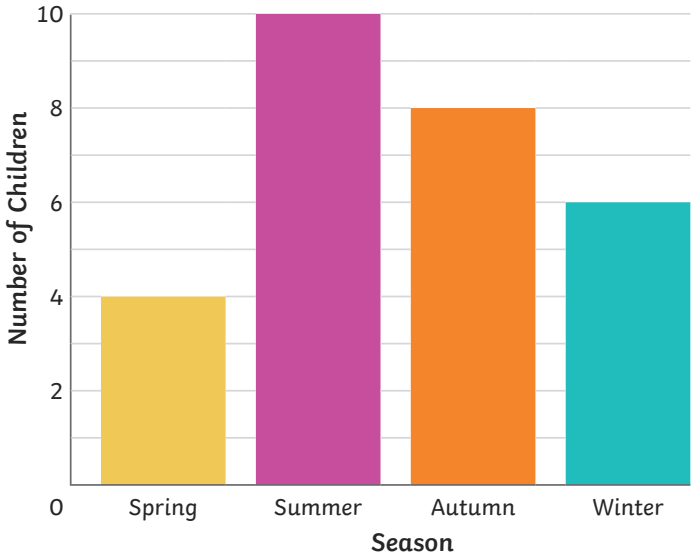

The bar chart shows what seasons the children from Class A were born in.

**a)** 2 children have birthdays in the spring. True or false? Explain your reasons.

_____

_____

**b)** Does the bar chart tell us how many birthdays are in July? Convince me.

_____

_____

**c)** What's the difference between the number of children born in autumn and winter?

**d)** How many children are in Class A altogether?

**2)** Draw a bar chart to show who was born in what season in your class.

Use what you know about bar charts to help you.